The Very Hungry Caterpillar Addition

Write the answers in the circles. Then write the number sentence on the line below.

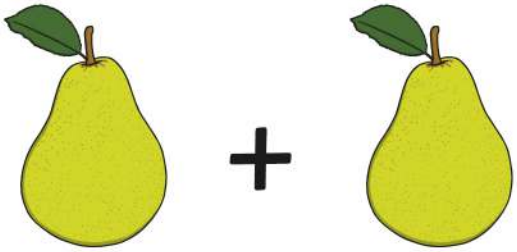

_____

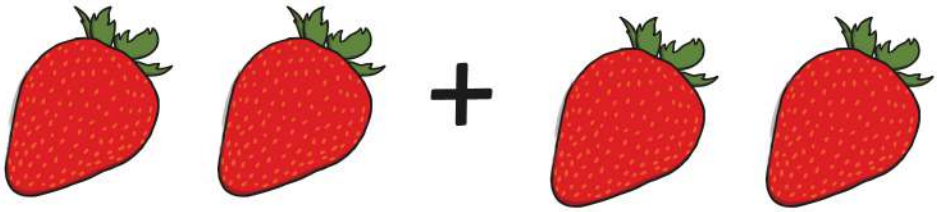

_____

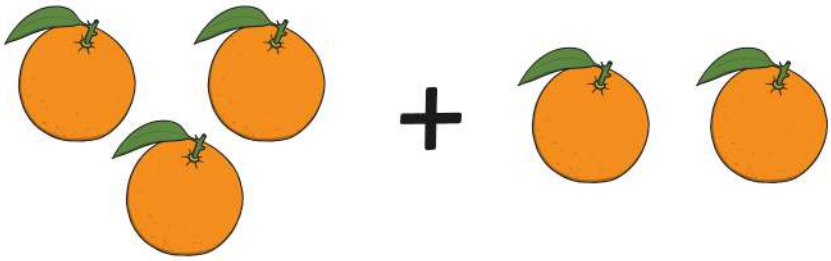

_____

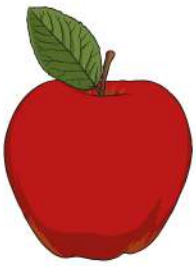

_____

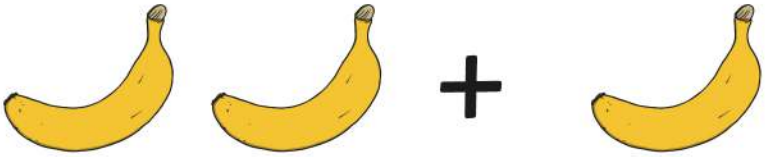

_____

The Very Hungry Caterpillar Addition

Write the answers in the circles. Then write the number sentence on the line below.

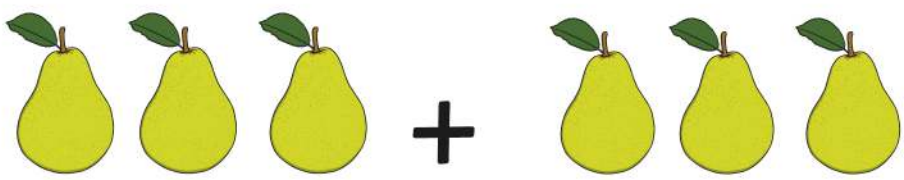

_____

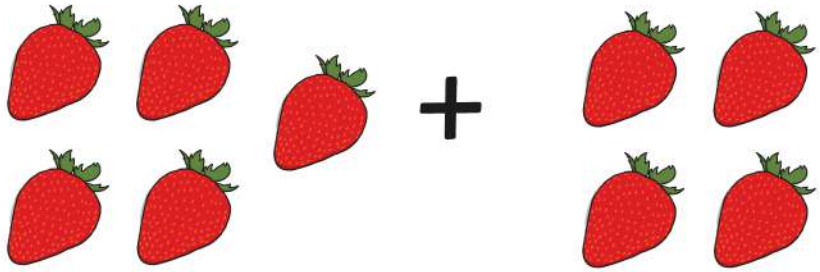

_____

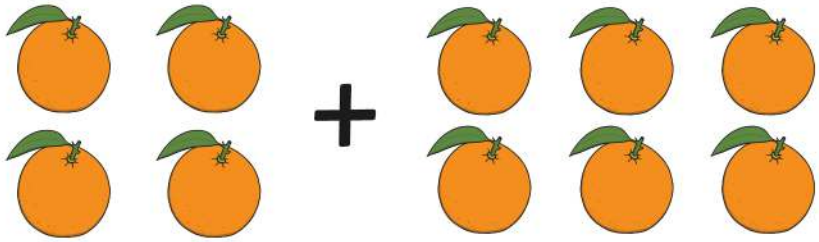

_____

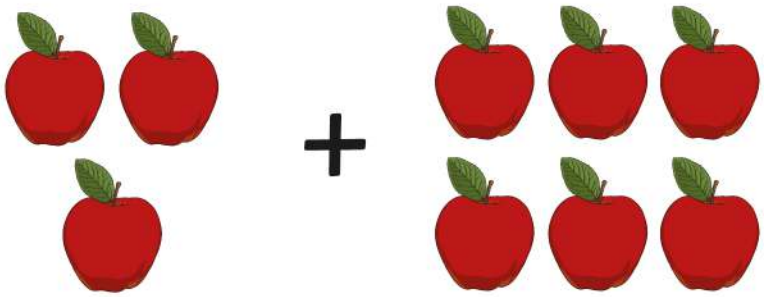

_____

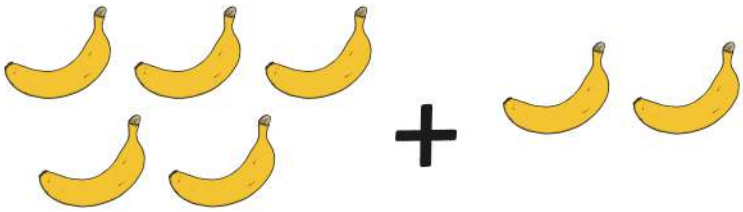

_____

The Very Hungry Caterpillar Addition

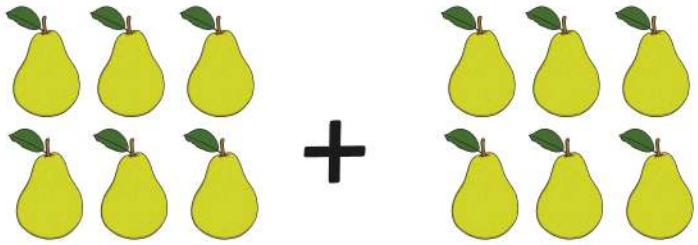

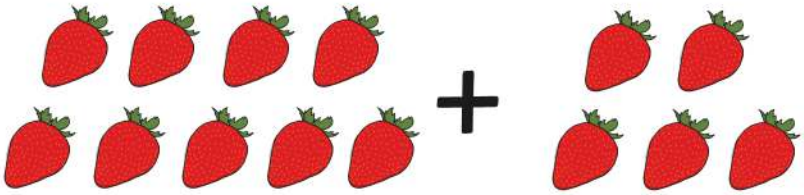

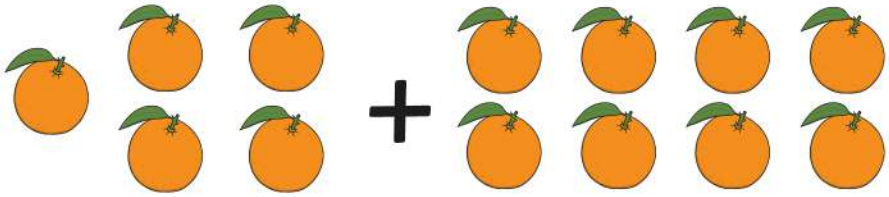

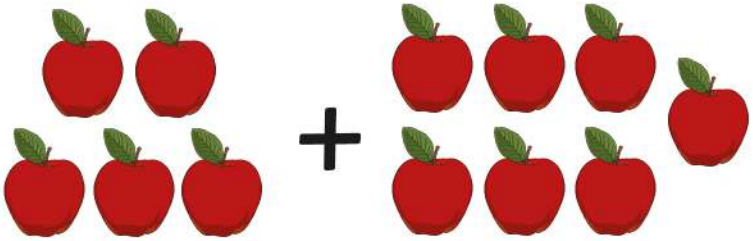

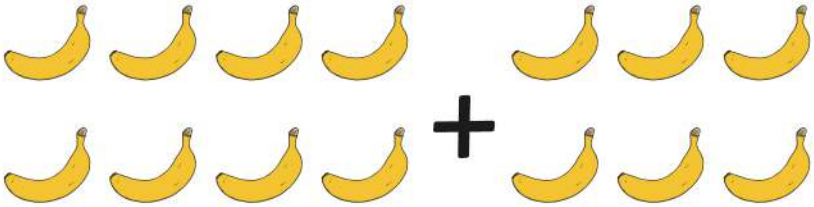

Write the answers in the circles. Then write the number sentence on the line below.